Graphing Quadratic Functions

1.

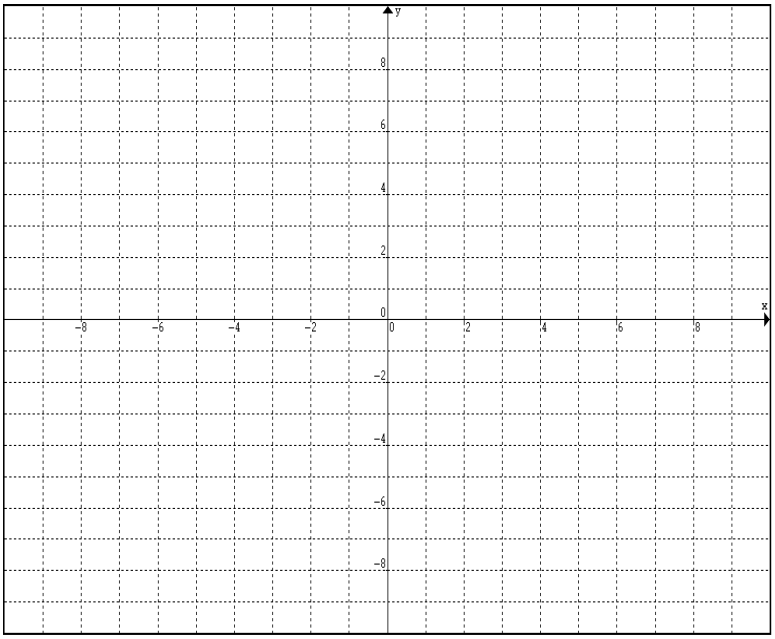

$f(x) = x^2$

Vertex =
y-intercept : x-intercept:

2.

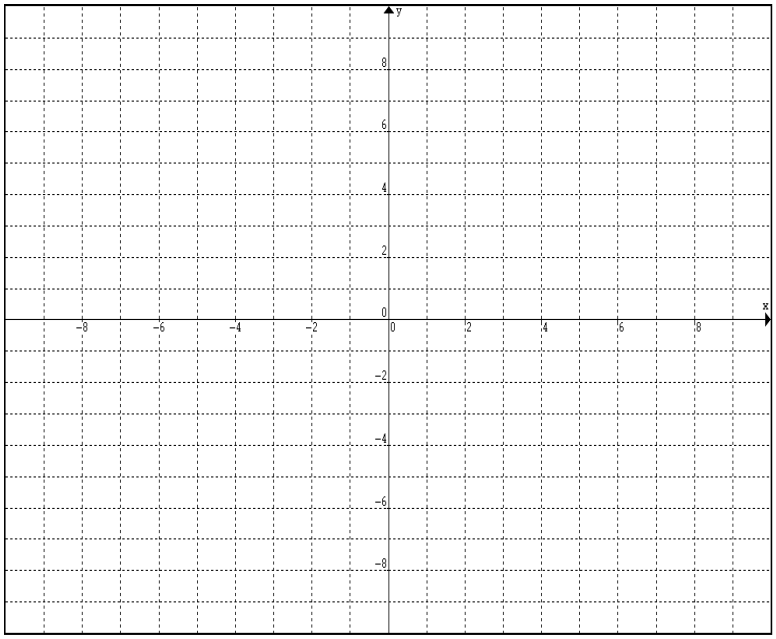

$f(x) = x^2 + 5$

Vertex =
y-intercept : x-intercept:

3.

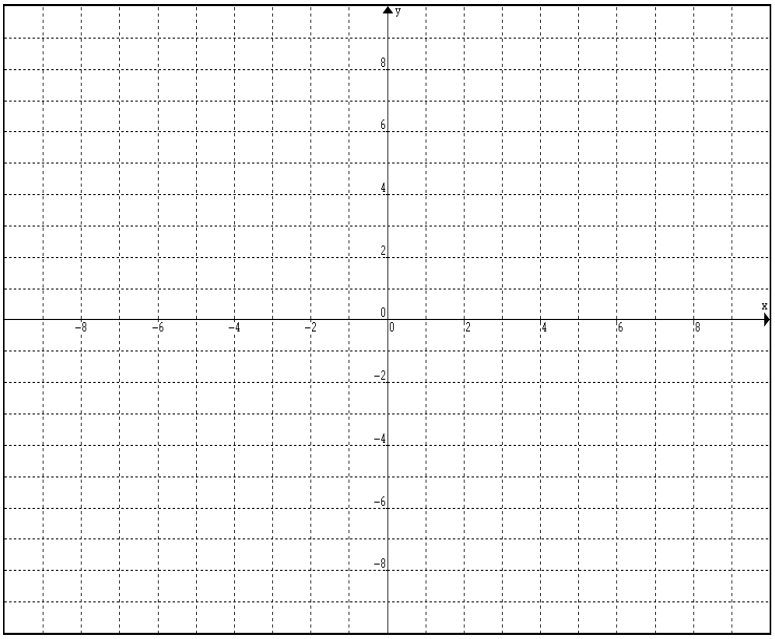

$f(x) = (x+3)^2$

Vertex =
y-intercept : x-intercept:

4.

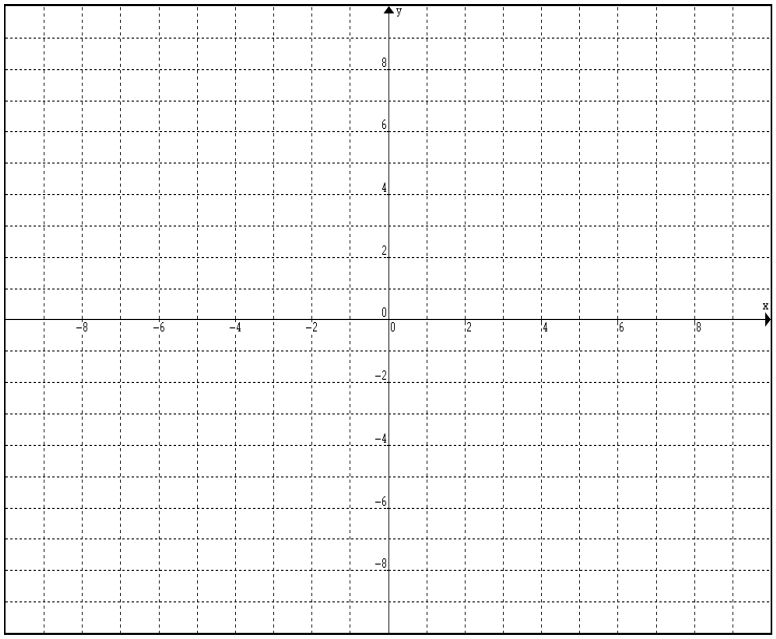

$f(x) = (x-4)^2 - 3$

Vertex =
y-intercept : x-intercept:

5.

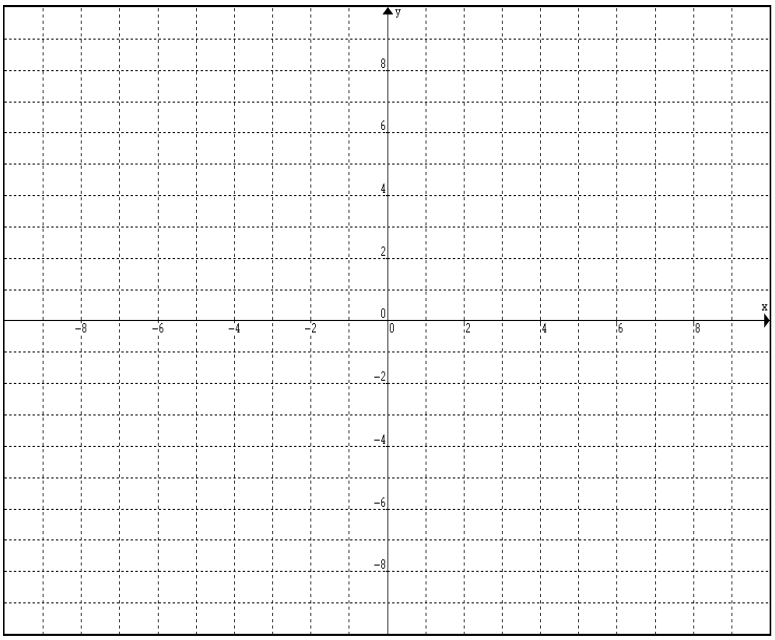

$f(x) = -x^2$

Vertex =
y-intercept : x-intercept:

6.

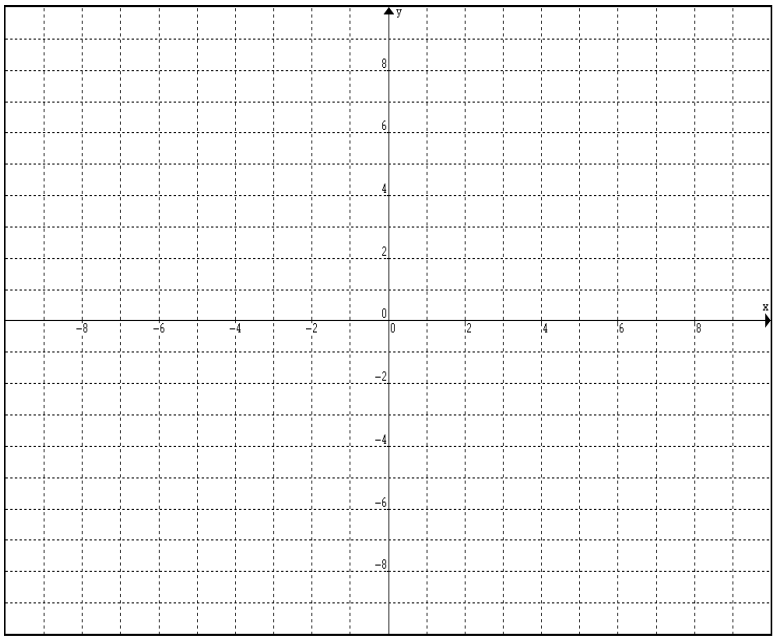

$f(x) = -x^2 + 4$

Vertex =
y-intercept : x-intercept:

7.

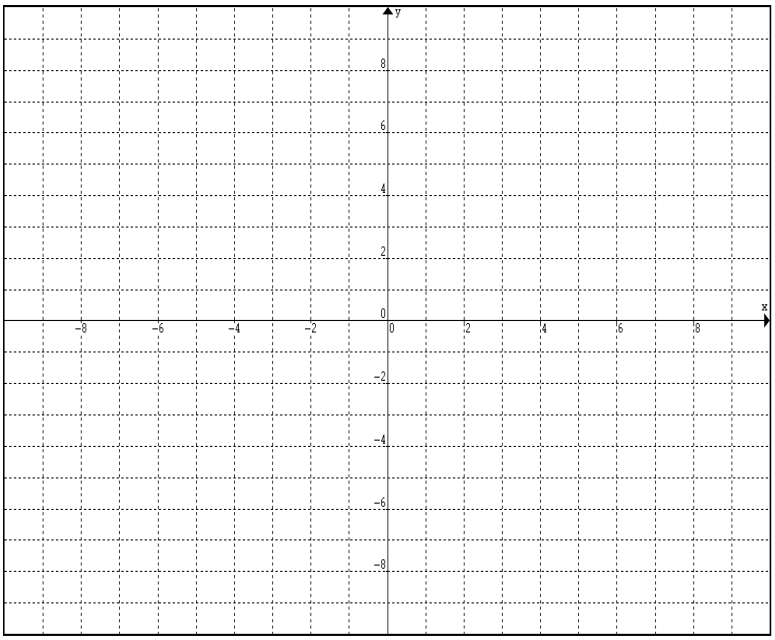

$f(x) = -(x+3)^2$

Vertex =
y-intercept : x-intercept:

8.

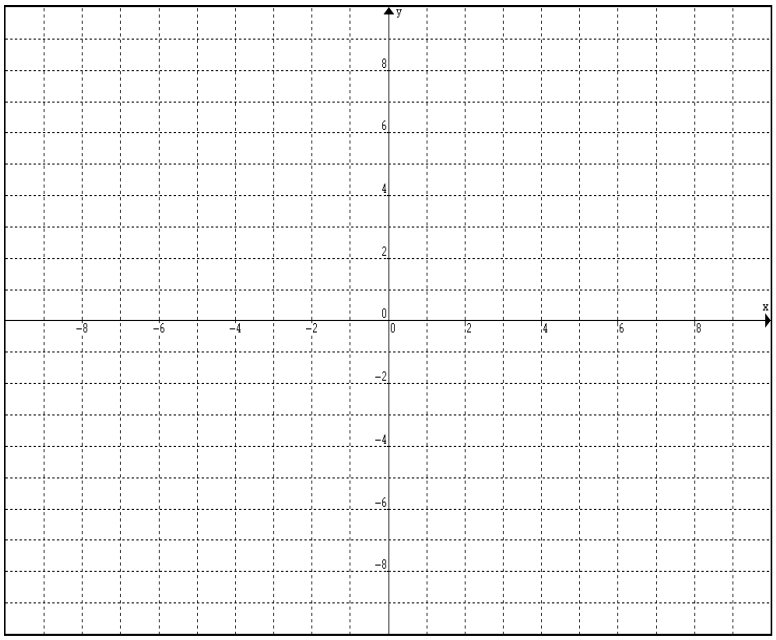

$f(x) = -(x-1)^2 - 3$

Vertex =
y-intercept : x-intercept:

9.

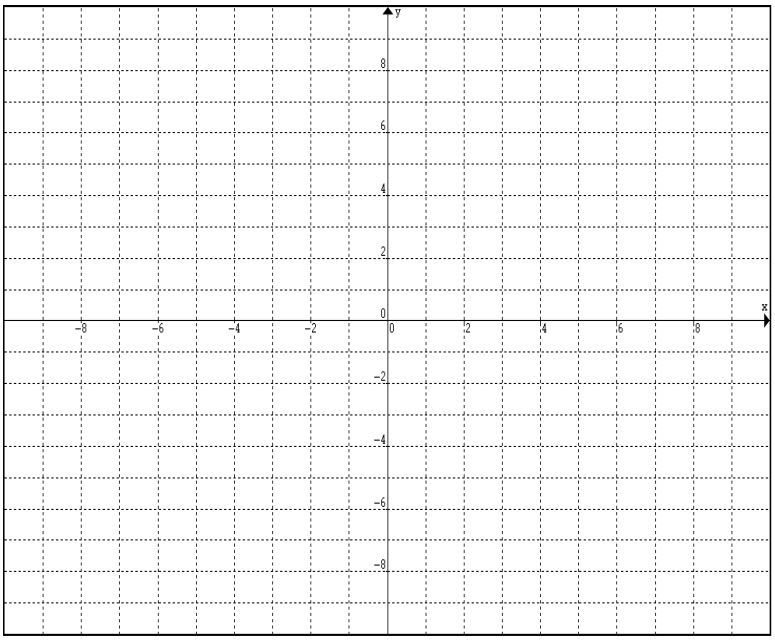

$f(x) = 2x^2$

Vertex =
y-intercept : x-intercept:

10.

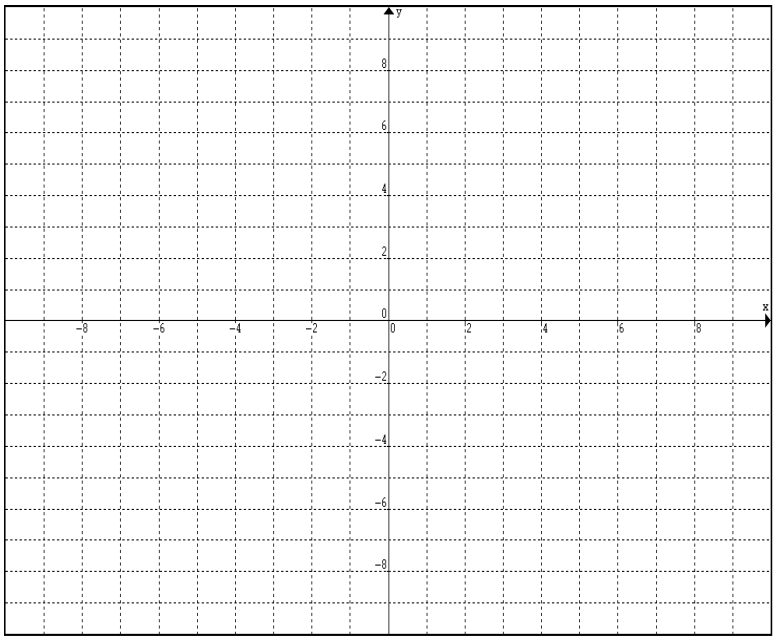

$f(x) = -2x^2$

Vertex =
y-intercept : x-intercept:

11.

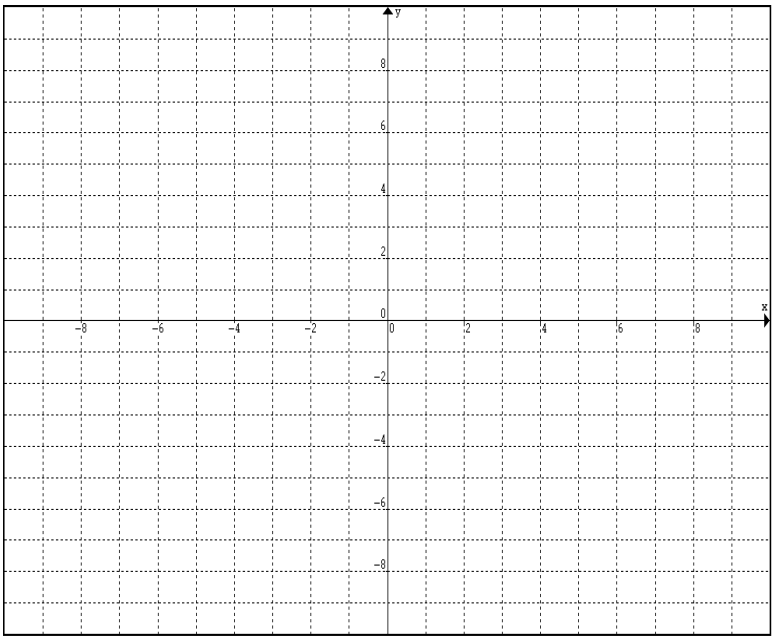

$f(x) = 2(x+3)^2 - 6$

Vertex =
y-intercept : x-intercept:

12.

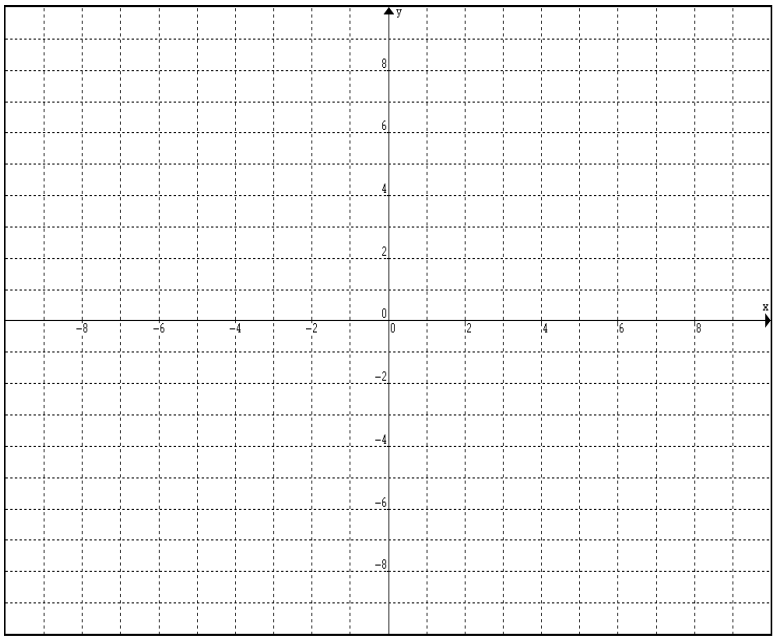

$f(x) = -2(x-1)^2 - 2$

Vertex =
y-intercept : x-intercept:

13.

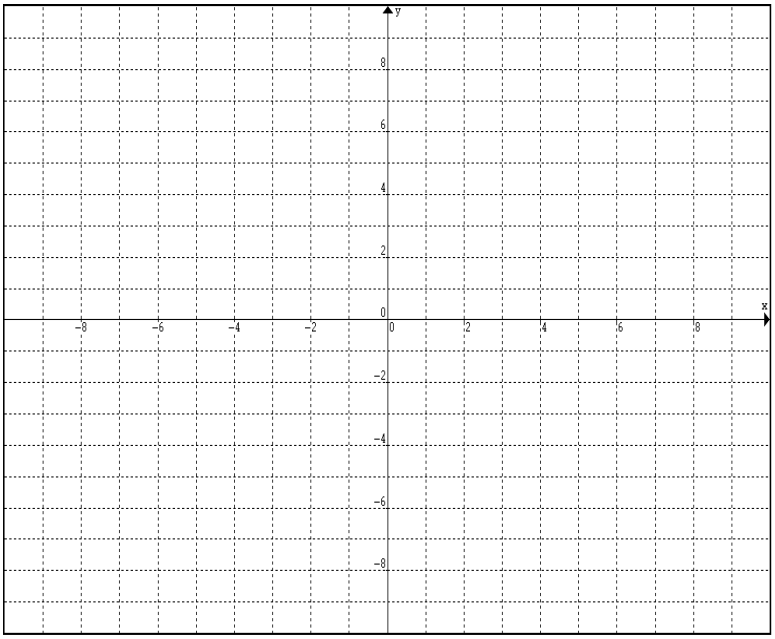

$f(x) = x^2 + 4x - 5$

Vertex =
y-intercept : x-intercept:

14.

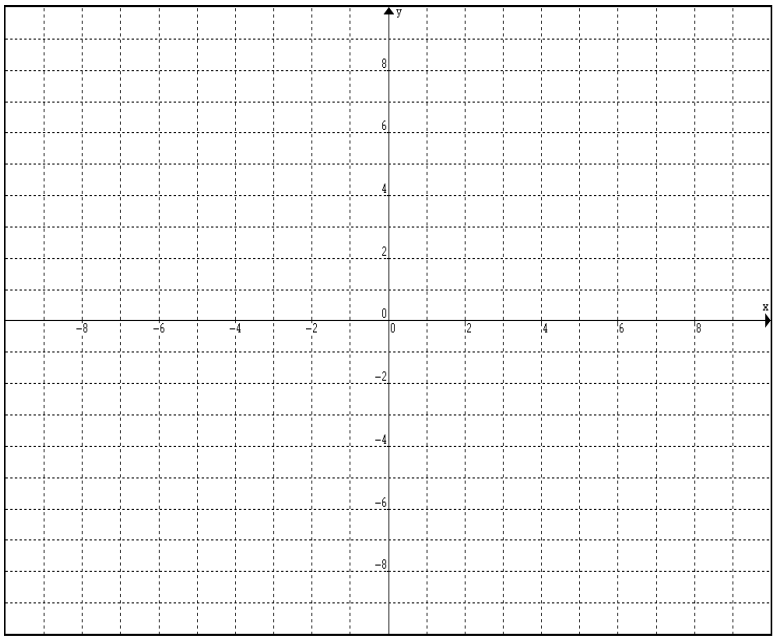

$f(x) = x^2 + 6x + 2$

Vertex =
y-intercept : x-intercept:

15.

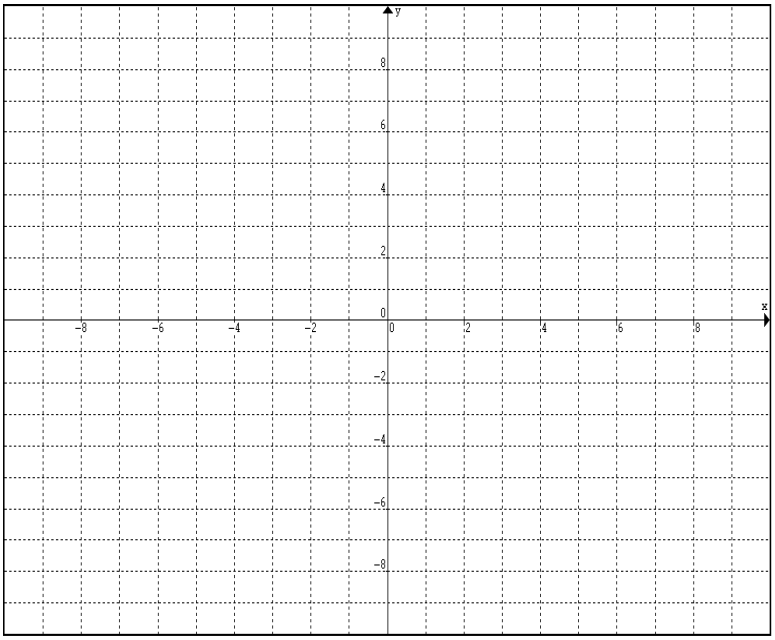

$f(x) = x^2 + 4x + 7$

Vertex =
y-intercept : x-intercept:

16.

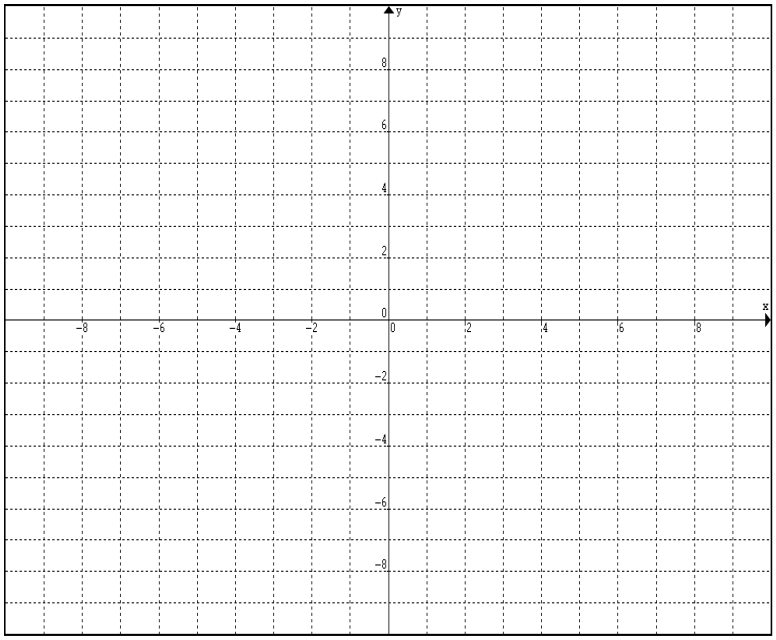

$f(x) = x^2 - 6x + 2$

Vertex =
y-intercept : x-intercept:

17.

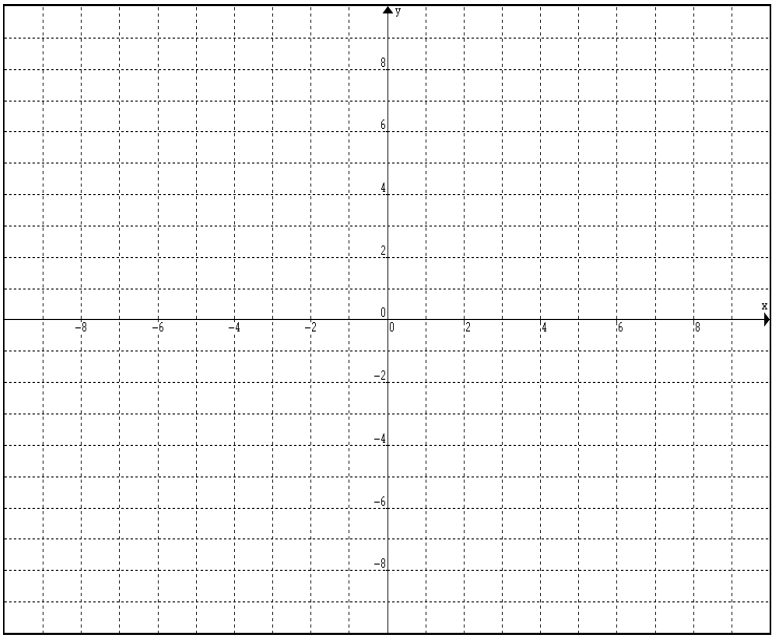

$f(x) = -x^2 + 6x - 2$

Vertex =
y-intercept : x-intercept:

18.

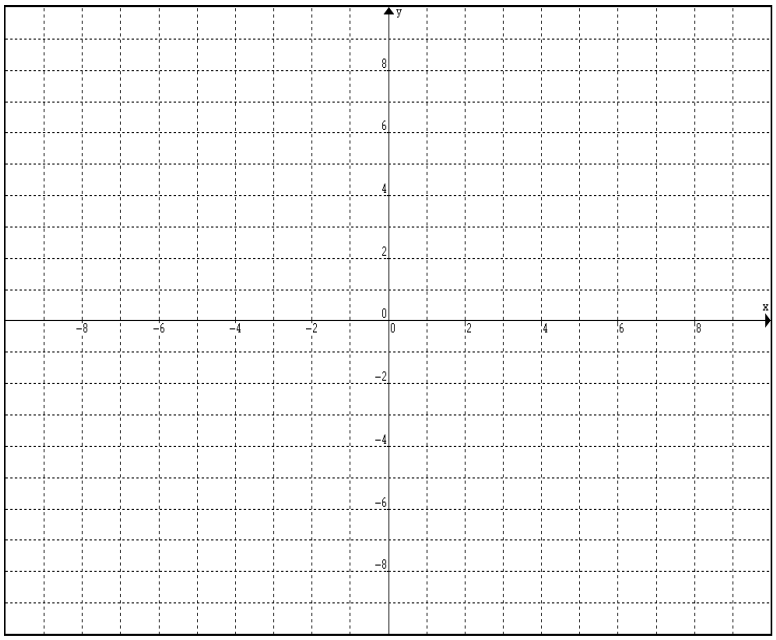

$f(x) = -x^2 - 4x - 7$

Vertex =
y-intercept : x-intercept:

19.

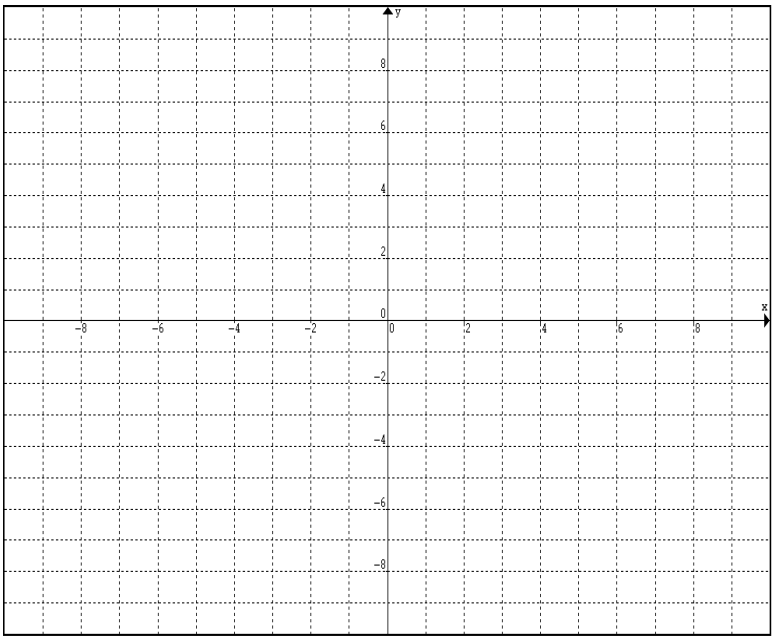

$f(x) = -x^2 - 6x - 3$

Vertex =
y-intercept : x-intercept:

20.

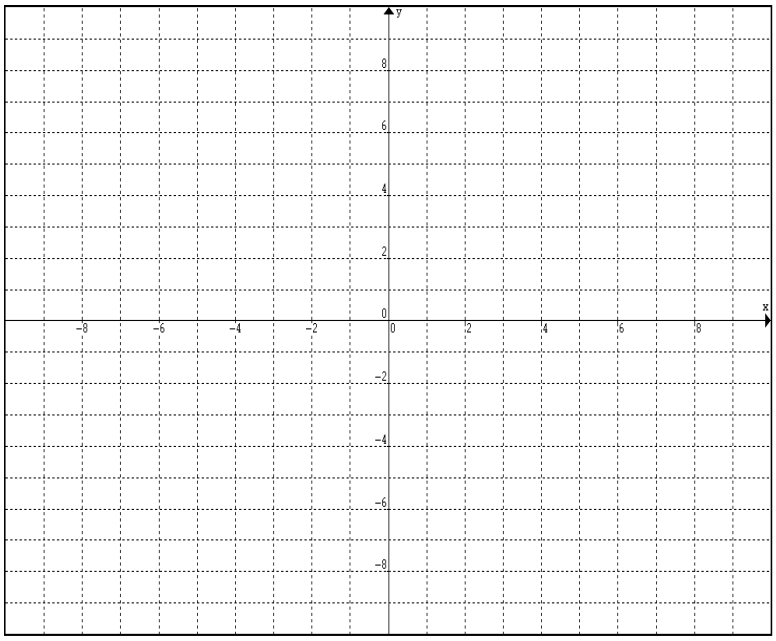

$f(x) = -x^2 + 4x + 4$

Vertex =
y-intercept : x-intercept:

21.

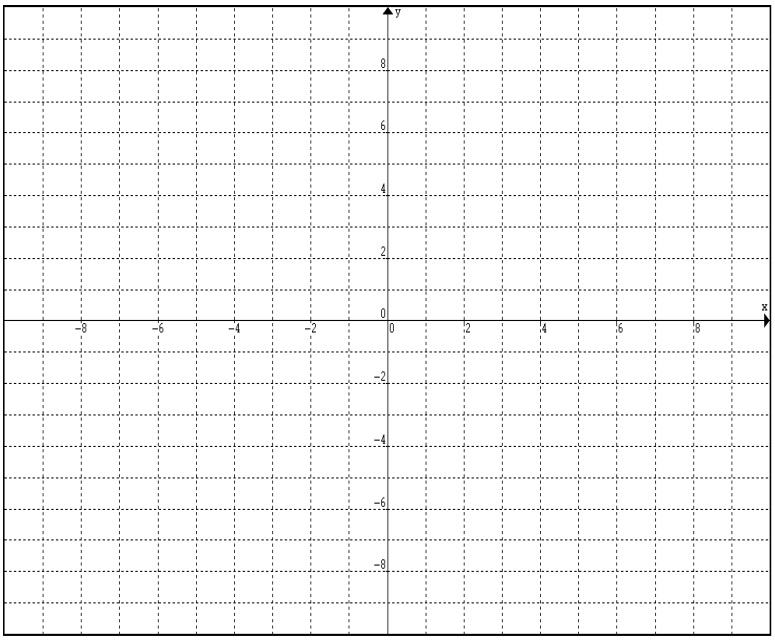

$f(x) = 2x^2 - 12x + 9$

Vertex =
y-intercept : x-intercept:

22.

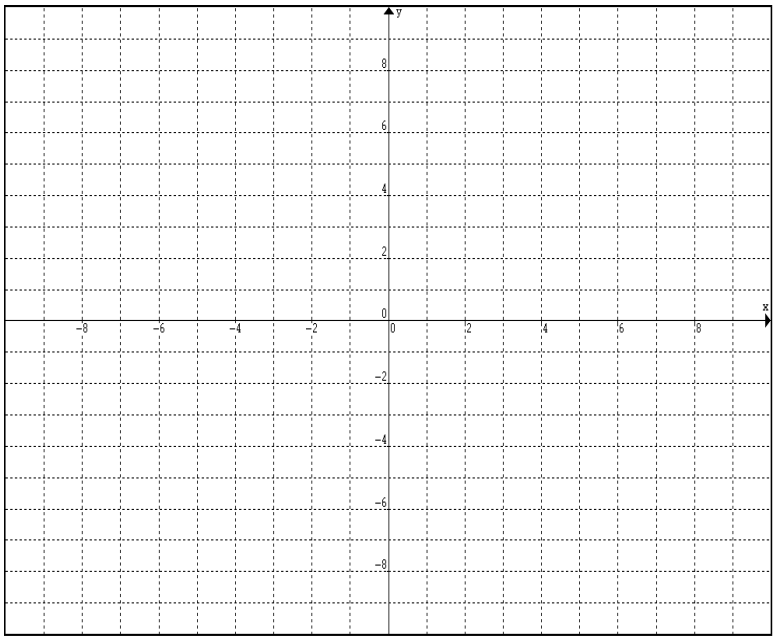

$f(x) = 3x^2 + 12x + 4$

Vertex =
y-intercept : x-intercept:

23.

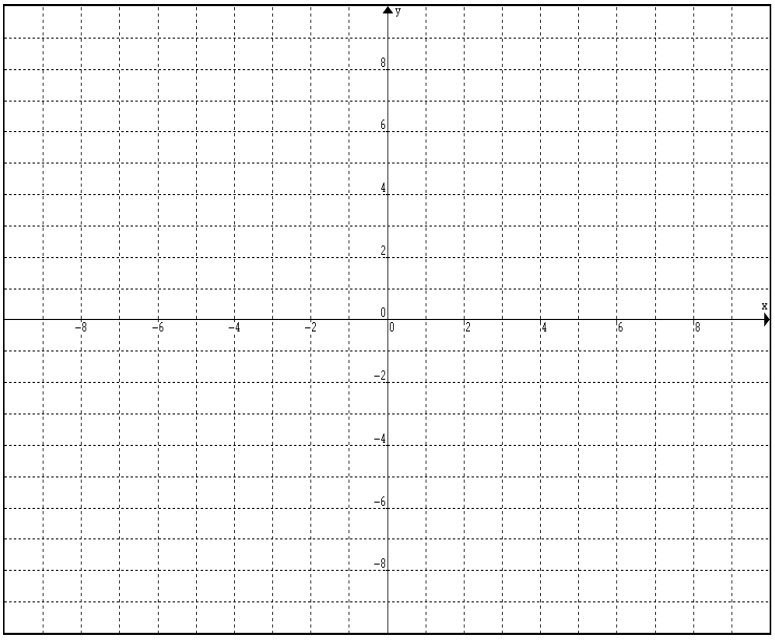

$f(x) = 4x^2 - 8x + 2$

Vertex =
y-intercept : x-intercept:

24.

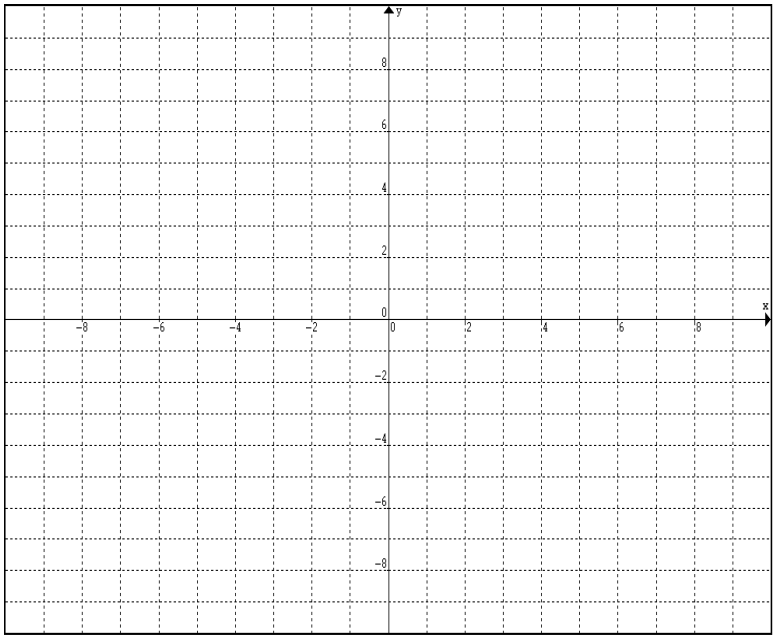

$f(x) = 2x^2 + 8x + 2$

Vertex =
y-intercept : x-intercept:

25.

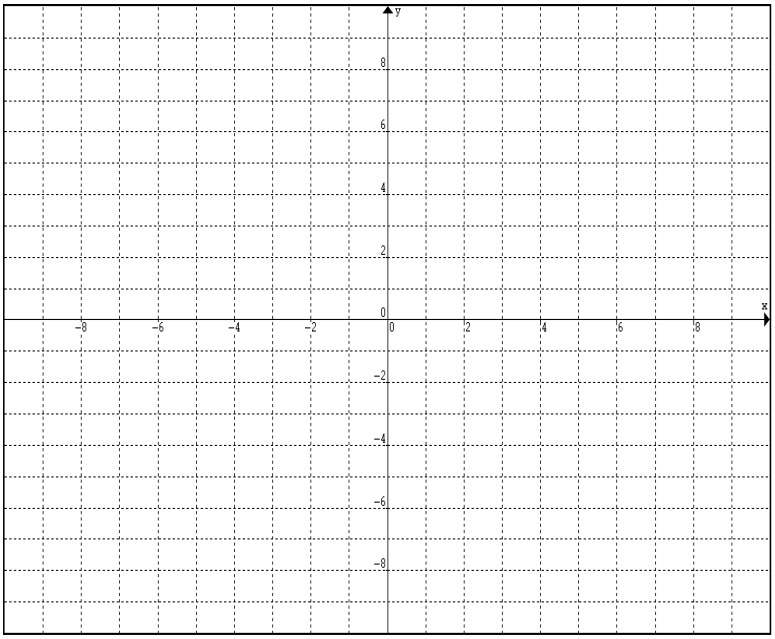

$f(x) = -2x^2 + 12x - 10$

Vertex =
y-intercept : x-intercept:

26.

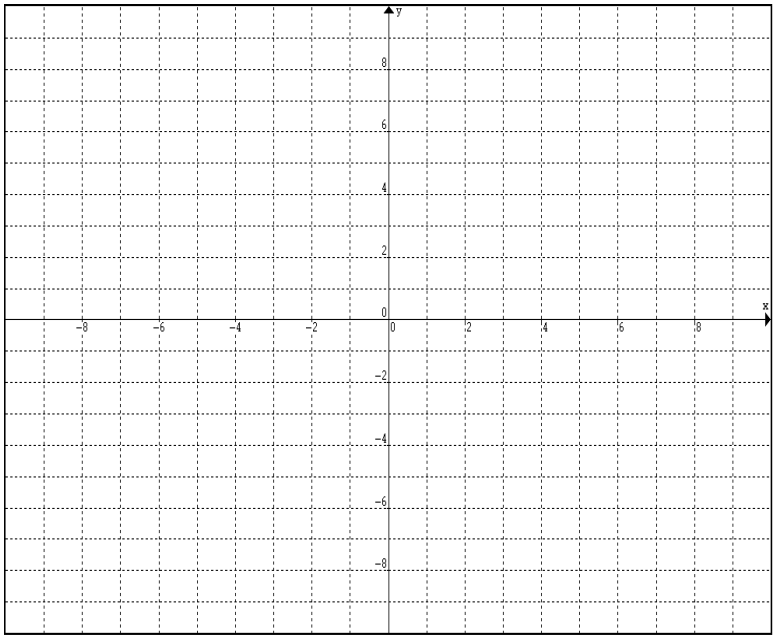

$f(x) = -3x^2 - 12x - 5$

Vertex =
y-intercept : x-intercept:

27.

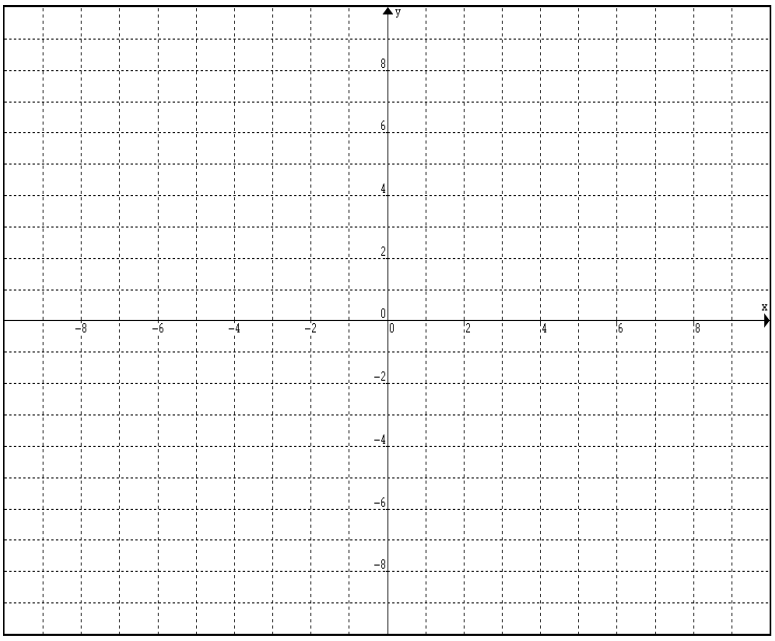

$f(x) = -3x^2 + 12x - 2$

Vertex =
y-intercept : x-intercept:

28.

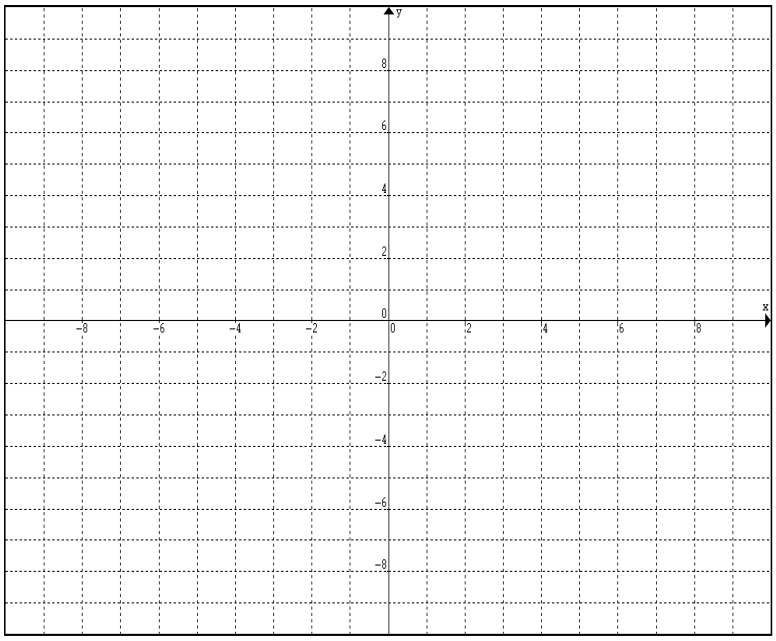

$f(x) = -4x^2 - 8x + 3$

Vertex =
y-intercept : x-intercept:

29.

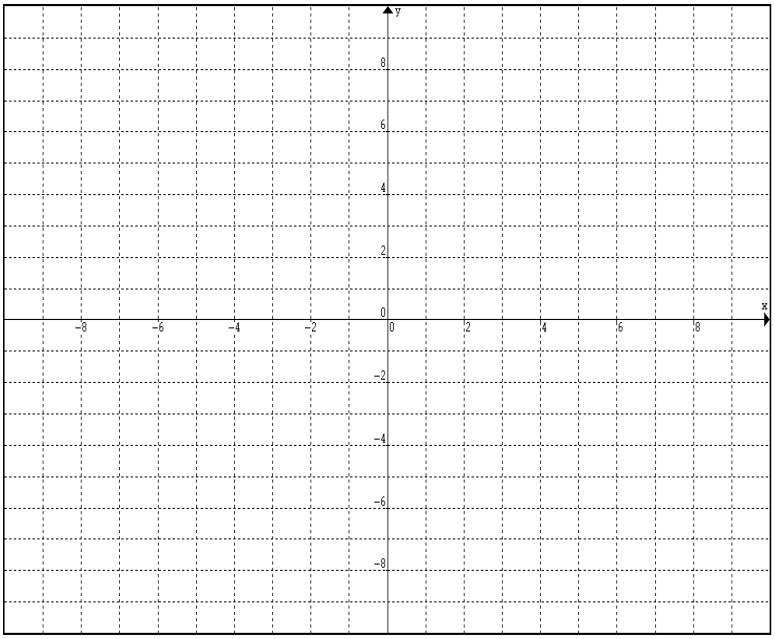

$f(x) = 2x^2 - 8x + 10$

Vertex =
y-intercept : x-intercept:

30.

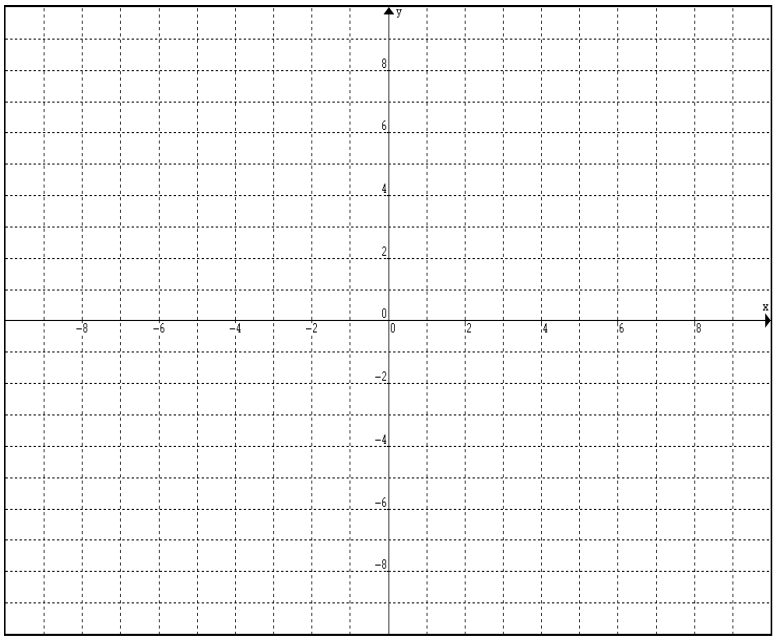

$f(x) = -3x^2 - 6x - 7$

Vertex =
y-intercept : x-intercept:

31.

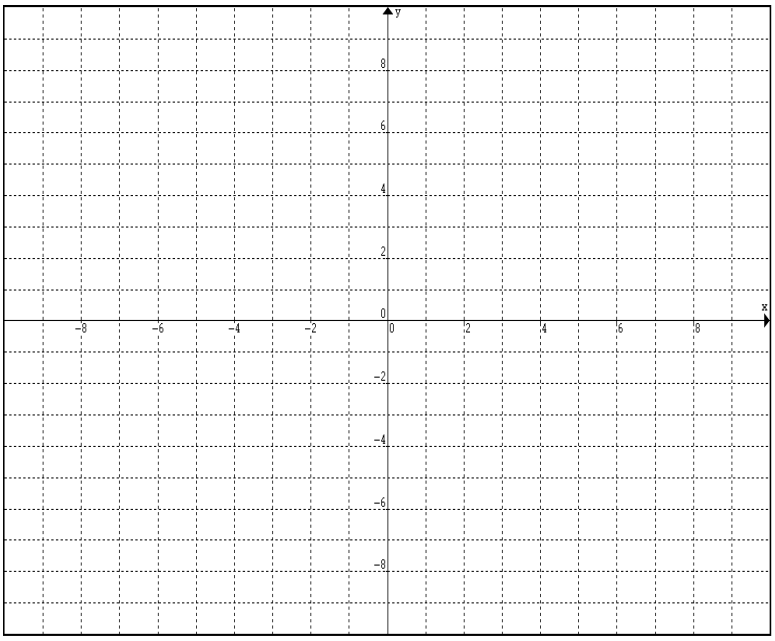

$f(x) = -2x^2 + 8x - 8$

Vertex =
y-intercept : x-intercept:

32.

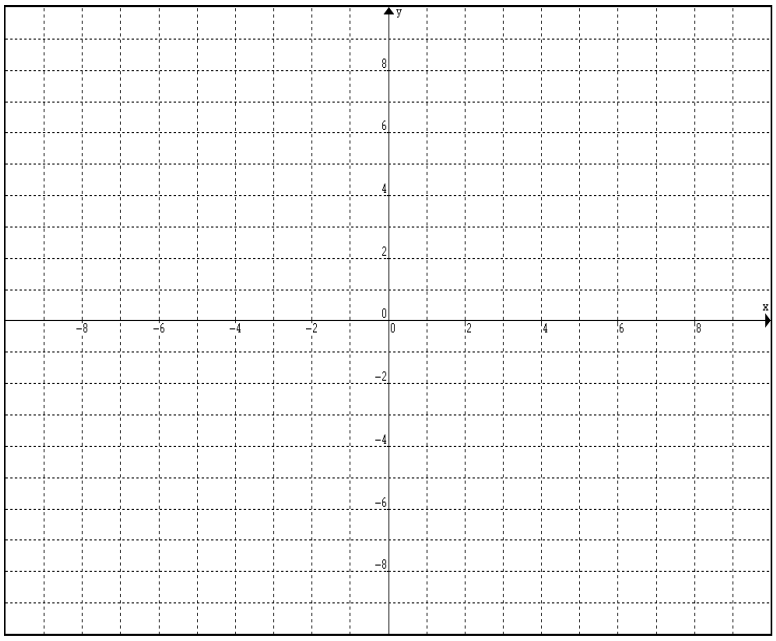

$f(x) = 3x^2 + 6x + 3$

Vertex =
y-intercept : x-intercept:

Write an equation of each graph below in the form $f(x) = a(x-h)^2 + k$**.**

33.

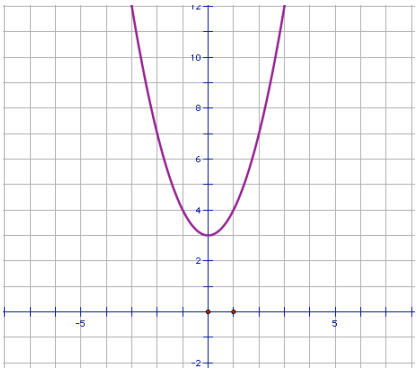

$f(x) =$ _____

34.

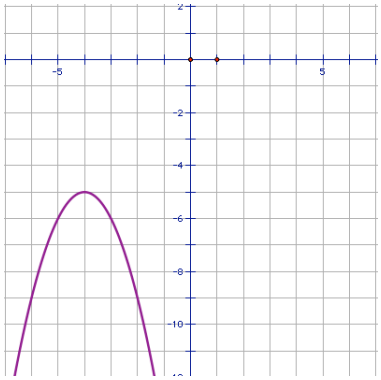

$f(x) =$ _____

35.

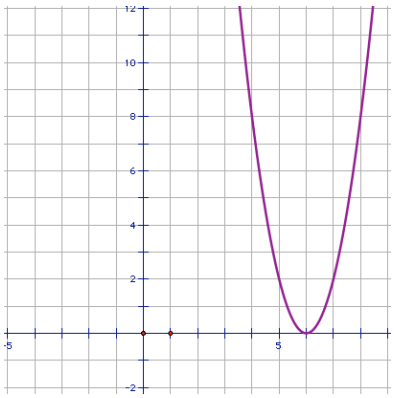

$f(x) =$ _____

36.

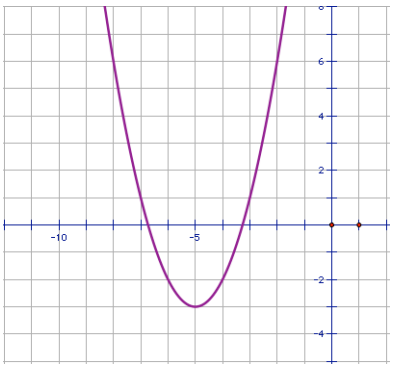

$f(x) =$ _____

37.

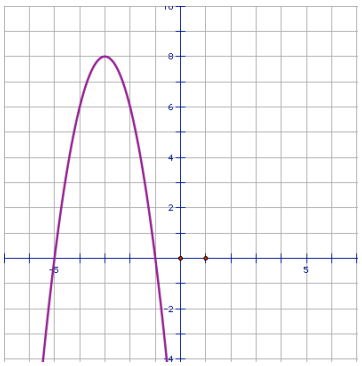

$f(x) =$ _____

38.

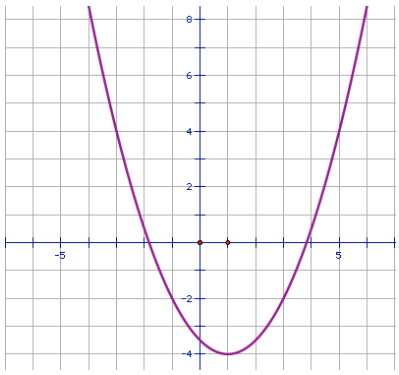

$f(x) =$ _____

39.

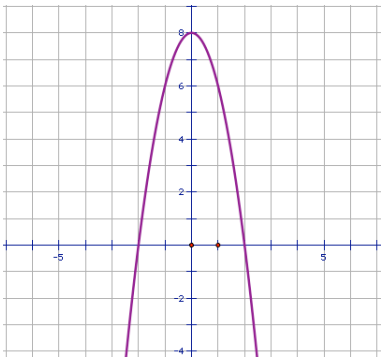

$f(x) =$ _____

40.

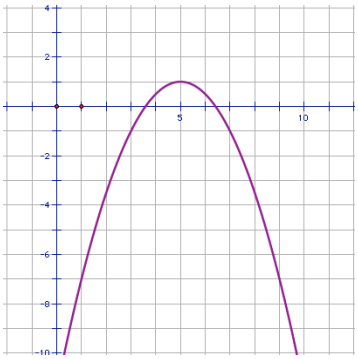

$f(x) =$ _____

41.

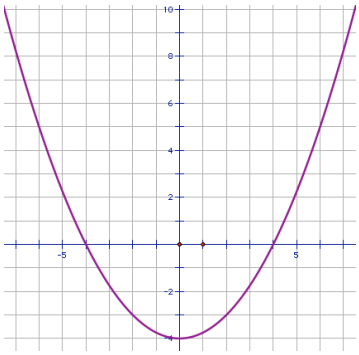

$f(x) =$ _____